Przeczytaj działania. Policz na rysunkach, ile elementów zostało. Napisz wyniki działań. W ostatnim ćwiczeniu napisz działanie.

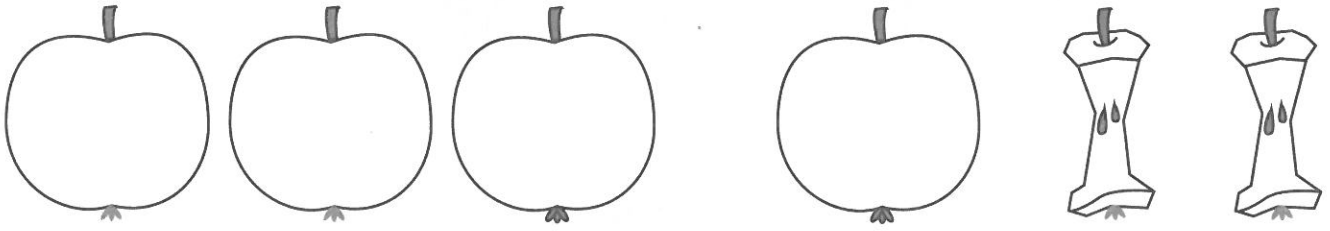

$3 - 2 = 1$

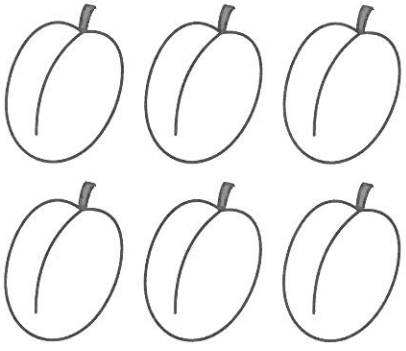

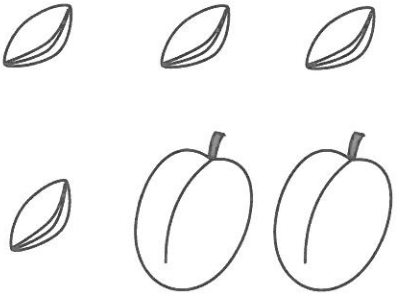

$6 - 4 =$

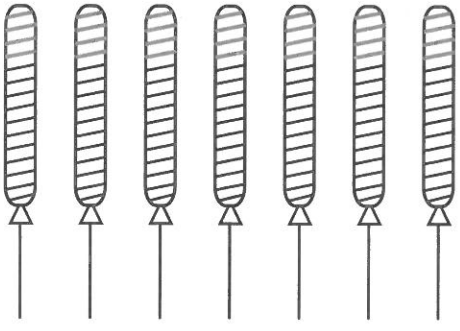

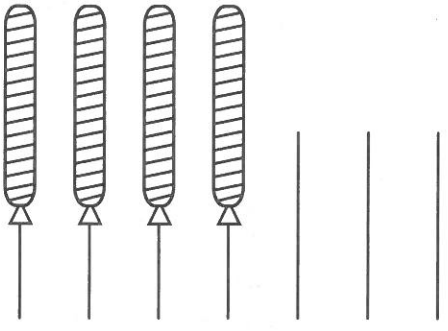

$7 - 3 =$

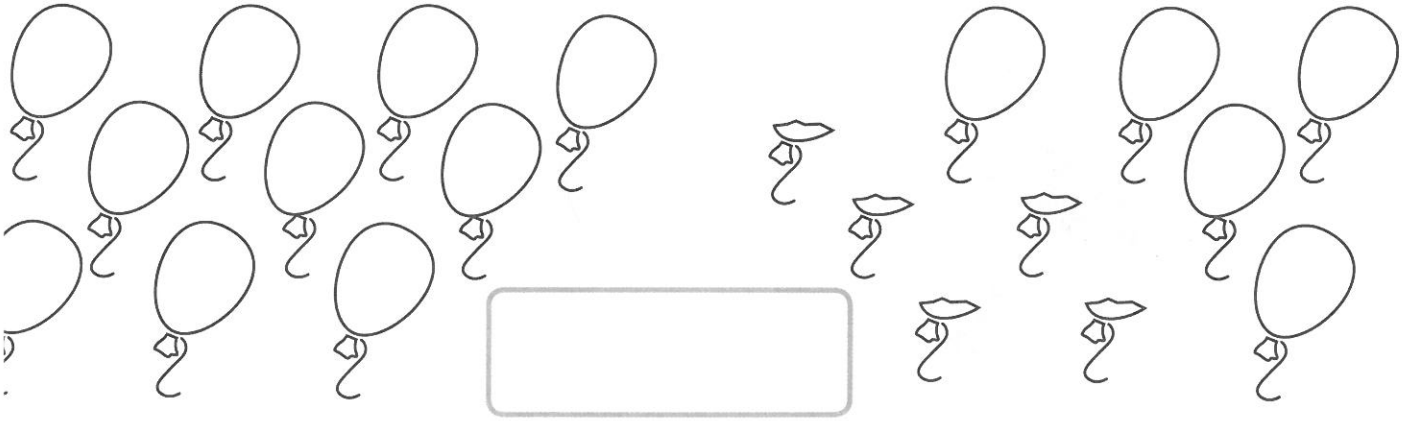